




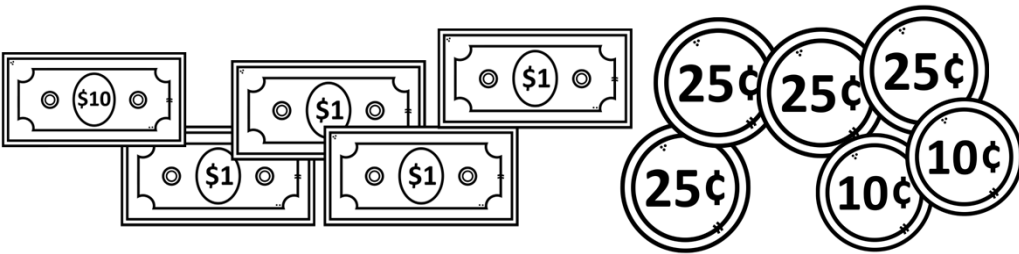
How Much Can I Put in my Bank?





Amounts to \$20.00


Add all of the coins and bills to show how much money I can put into my bank.


1  = \$

2  = \$

3  = \$

4  = \$

5  = \$

6  = \$